

**WEEK 4**

**Gr RR**

**M SWANEPOEL**

**NUMBERS**


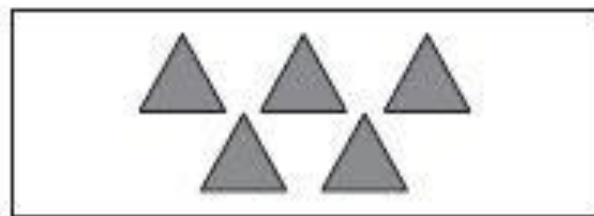









NAME \_\_\_\_\_

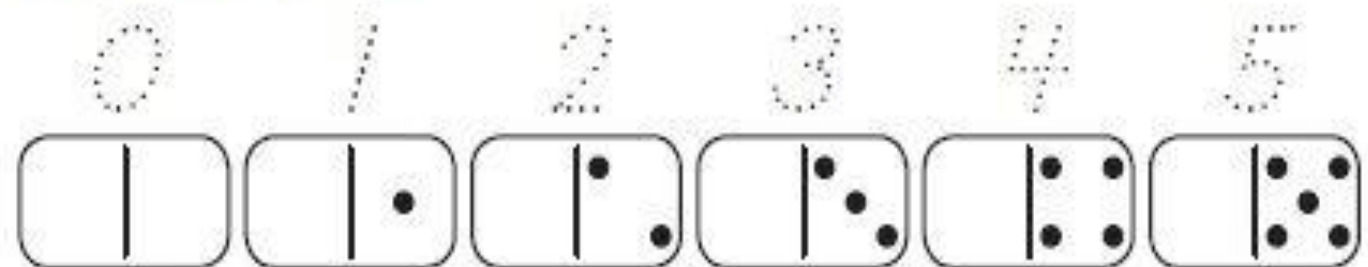
DATE \_\_\_\_\_

## Sets & Numbers Match

1 Draw a line to match each set to the number that tells how many. Trace the number three times.




2 Trace the numbers below.





# Counting forward or back

Draw pathways by writing the missing numbers.



**Caterpillar Counting to 10**  
Write the missing numbers on the line.

1  2  4 5

0  2   5

**Caterpillar Counting Backwards from 10**  
Write the missing numbers on the line.

10  7  5

7   4

**Caterpillar Counting to 20**  
Write the missing numbers on the line.

5   8

17   14  12

**Caterpillar Counting Backwards from 20**  
Write the missing numbers on the line.

20  13   10

2     7

**Caterpillar Skip Counting in 2's**  
Write the missing numbers on the line.

2   6  10

8    16